זיהוי מספרים - כמה נקודות יש לחיפושית?

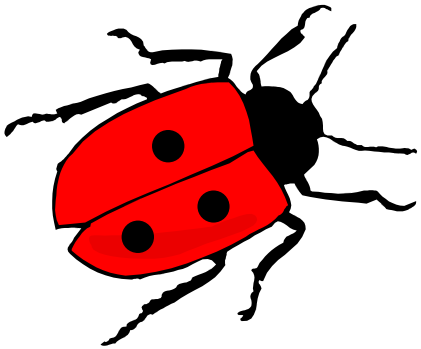

1 3 2 4

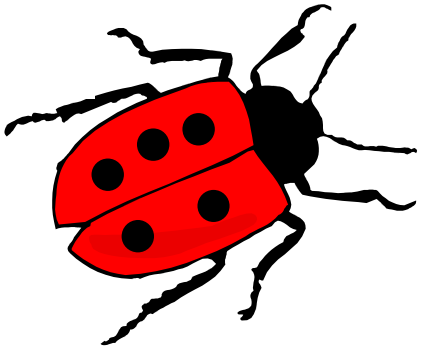

1 6 5 4

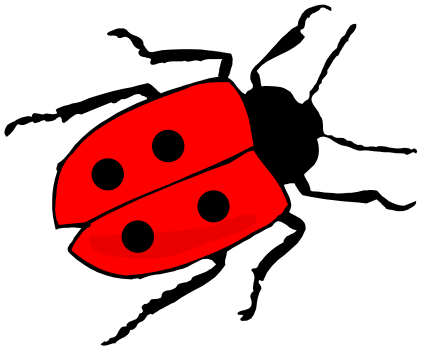

1 3 5 4

זיהוי מספרים - כמה נקודות יש לחיפושית?

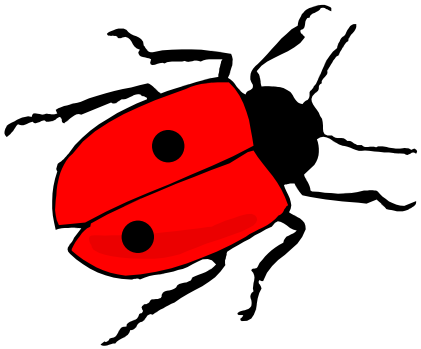

1 3 2 4

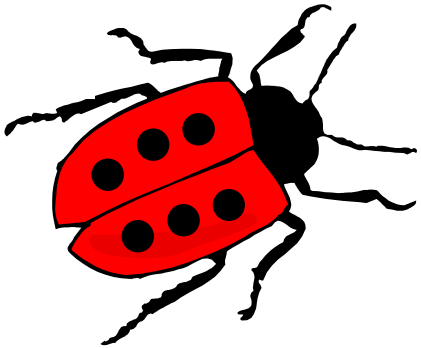

6 7 5 8

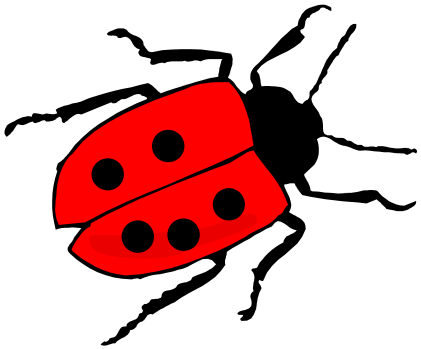

1 3 5 4